Πρόσθεση

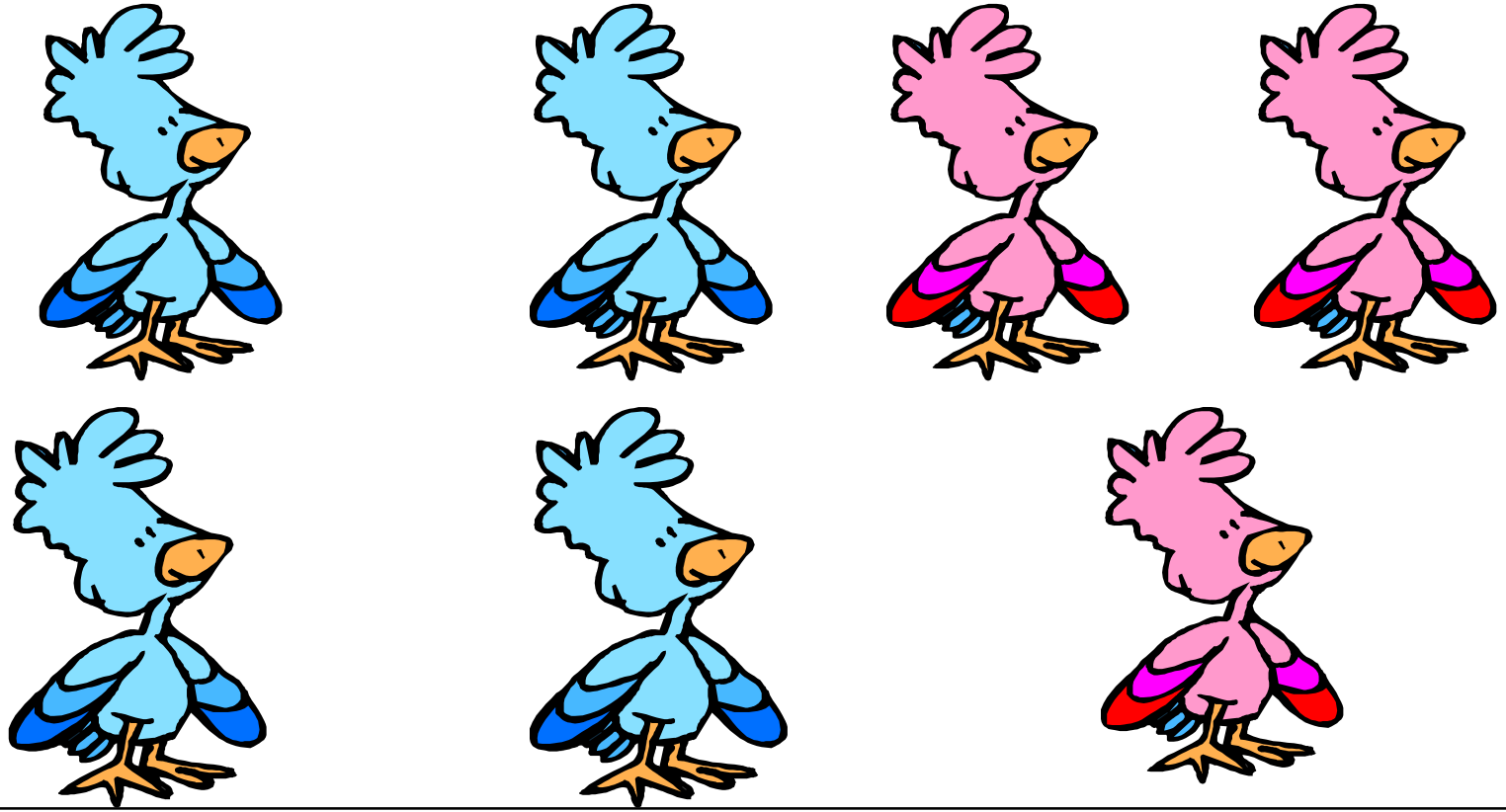

$$4 + 3 = 7$$

Αφαίρεση

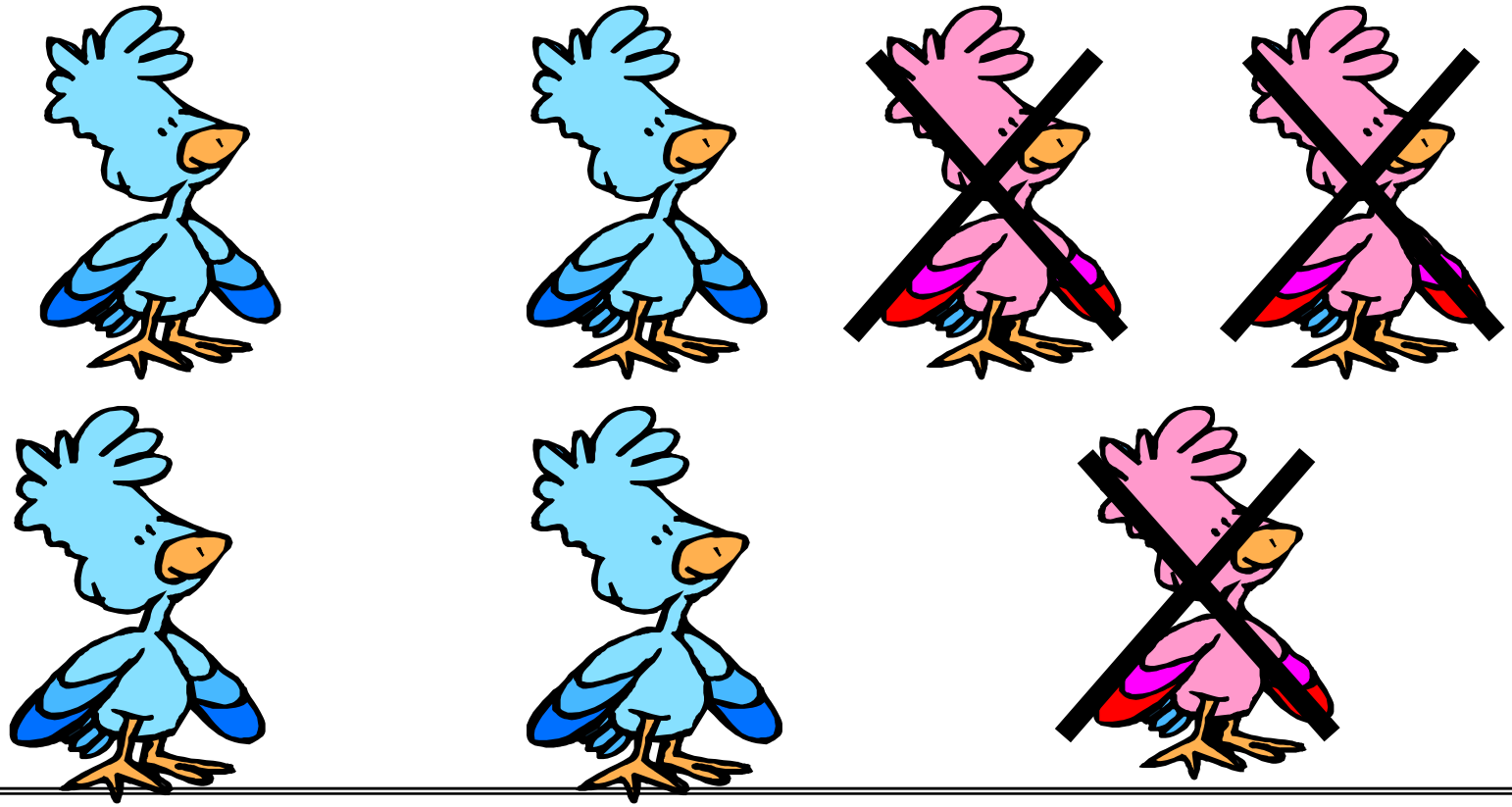

$$7 - 3 = 4$$

Πολλαπλασιασμός

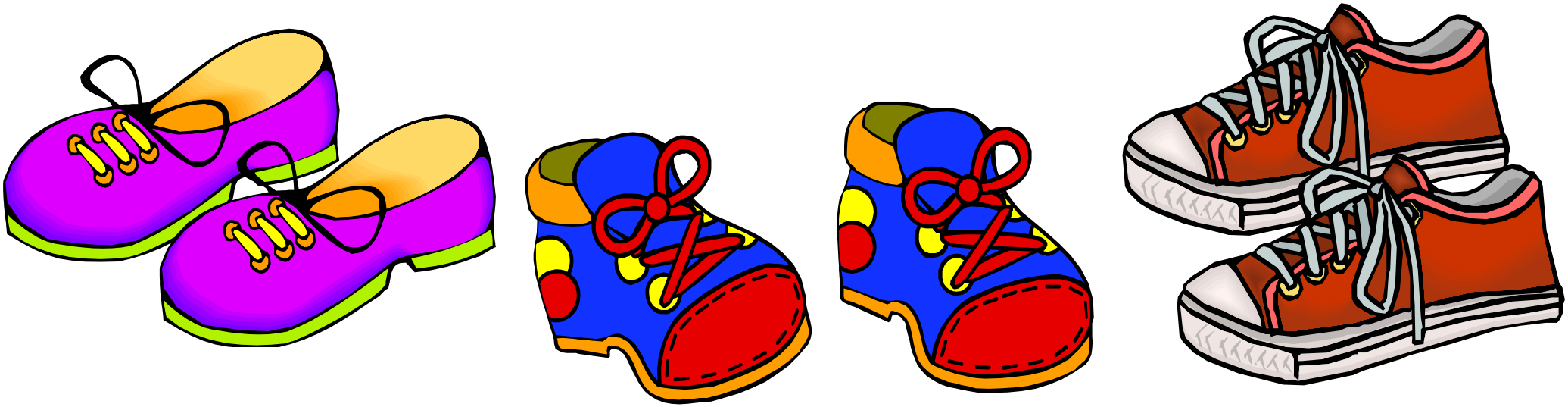

$$3 \times 2 = 6$$

Διαίρεση

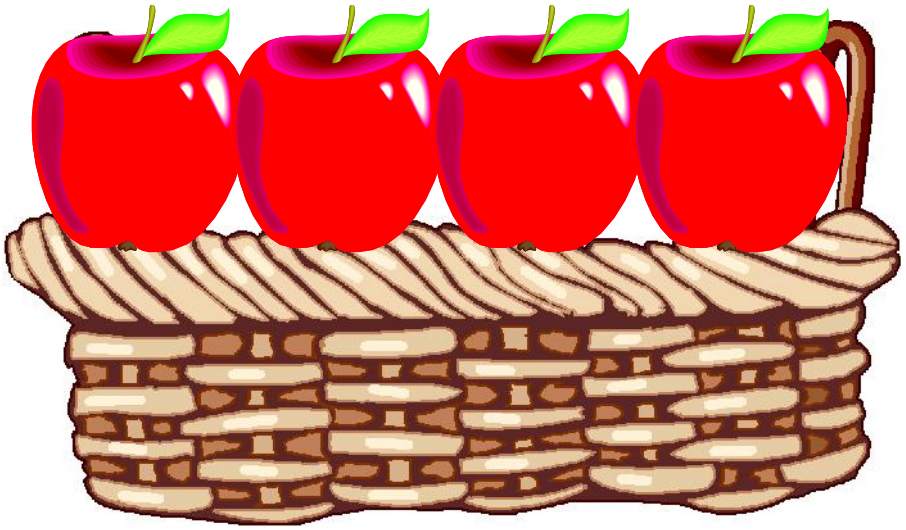

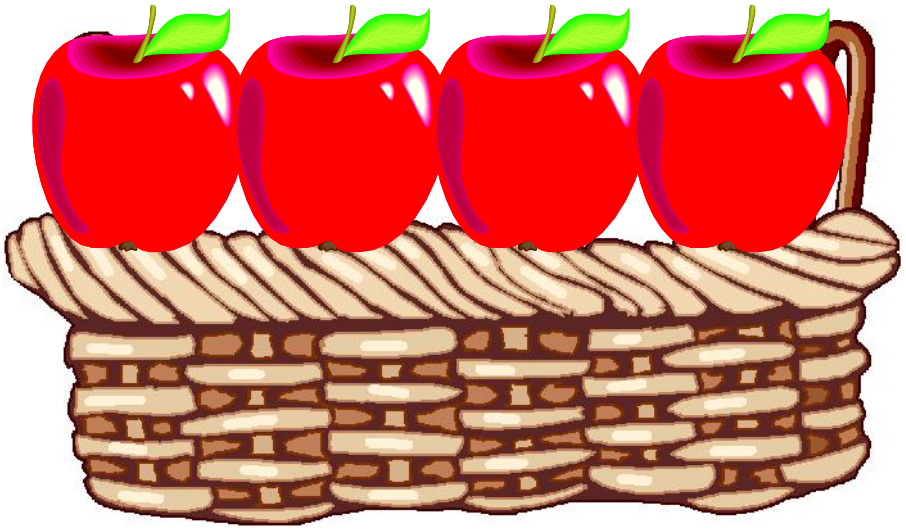

$$8 \div 2 = 4$$