ΔΗΜΟΤΙΚΟ ΣΧΟΛΕΙΟ ……

Όνομα: _____ Τάξη: _____

Πρόσθεσε μέχρι το 20

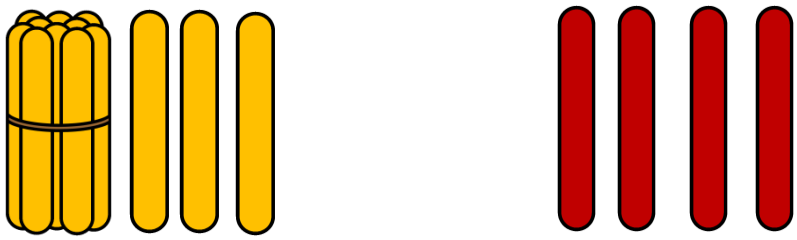

□ + □ = □

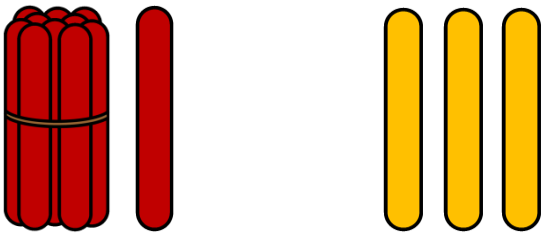

□ + □ = □

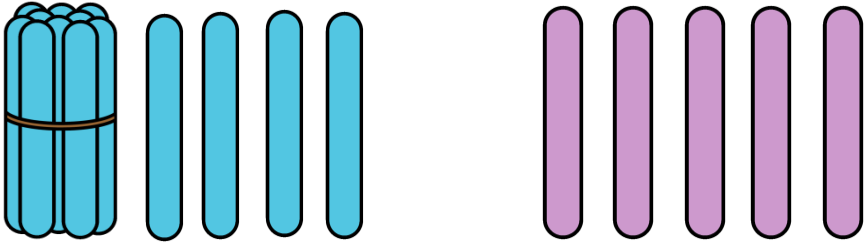

□ + □ = □

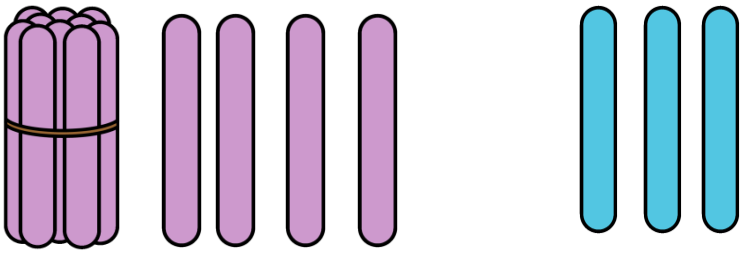

□ + □ = □

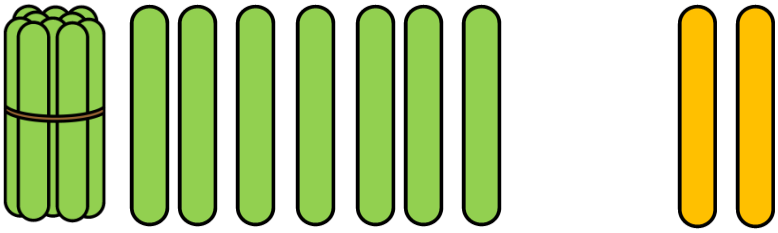

□ + □ = □

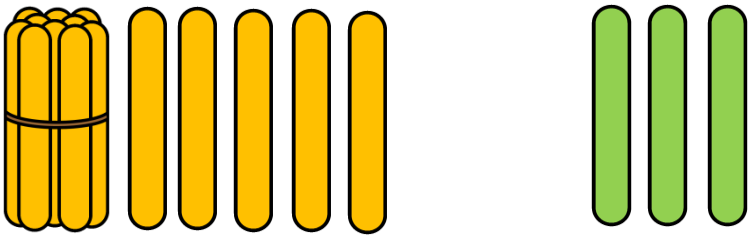

□ + □ = □

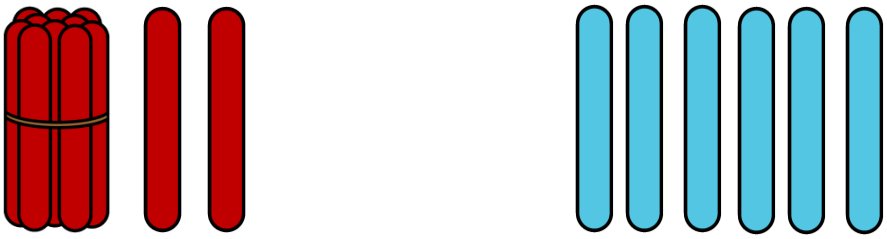

□ + □ = □

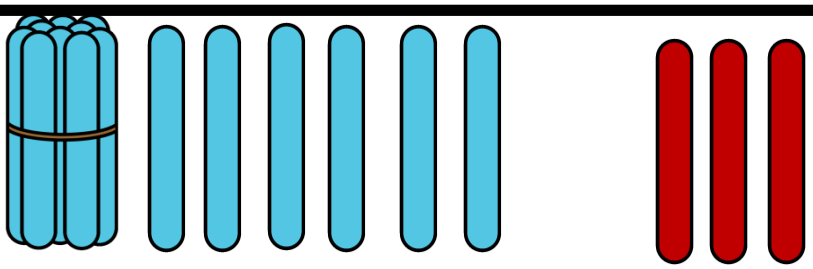

□ + □ = □

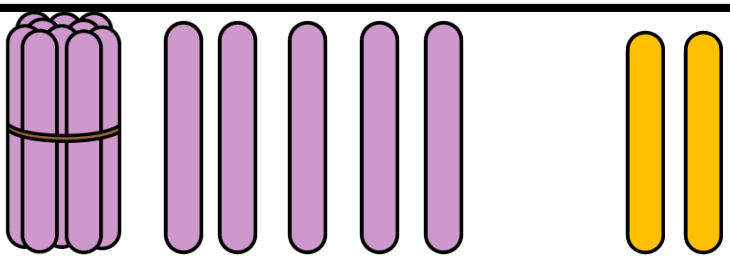

□ + □ = □